Name:_____ Date:_____

**PC11 Ch3/4 HW Lesson 3 Graphing Quadratic Functions by factoring** $y = ax^2 + bx + c$

1. For each of the following quadratic functions find the coefficients *"a,b,c"* and then find i) the Coordinates of the Vertex and the iii) Domain and Range

| | |
|---|---|
| a) $y = x^2 + 3x - 18$<br>$a =$ $b =$ $c =$<br><br>X-intercepts: Axis of Symmetry:<br>*Vertex*: Y-intercept: | b) $y = (2x-1)(x+3)$<br>$a =$ $b =$ $c =$<br><br>X-intercepts: Axis of Symmetry:<br>*Vertex*: Y-intercept: |
| c) $y = x^2 - 12x + 35$<br>$a =$ $b =$ $c =$<br><br>X-intercepts: Axis of Symmetry:<br>*Vertex*: Y-intercept: | d) $y = 6x^2 + 13x - 5$<br>$a =$ $b =$ $c =$<br><br>X-intercepts: Axis of Symmetry:<br>*Vertex*: Y-intercept: |
| e) $y = 2x(x-4)$<br>$a =$ $b =$ $c =$<br><br>X-intercepts: Axis of Symmetry:<br>*Vertex*: Y-intercept: | f) $y = 6x^2 + 5x - 4$<br>$a =$ $b =$ $c =$<br><br>X-intercepts: Axis of Symmetry:<br>*Vertex*: Y-intercept: |

Copyright All Rights Reserved at www.BCMath.ca

2. Graph each of the following quadratic functions by finding the vertex, x-intercepts, and y-intercept. Label the vertex and axis of symmetry on your graph.

a)

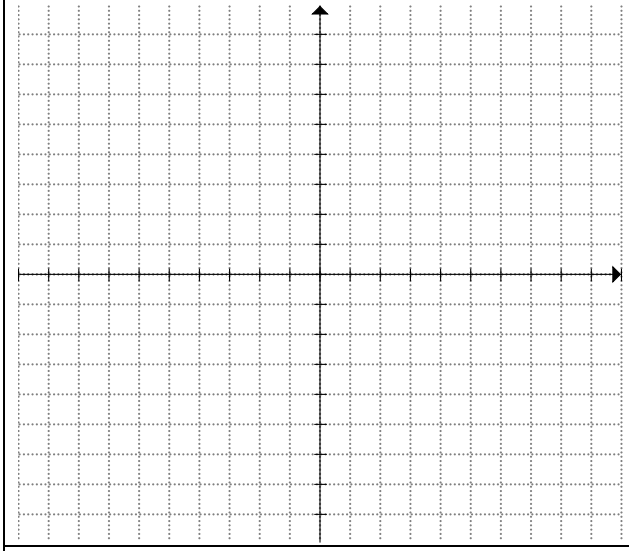

$f(x) = (x-4)(x+1)$

b)

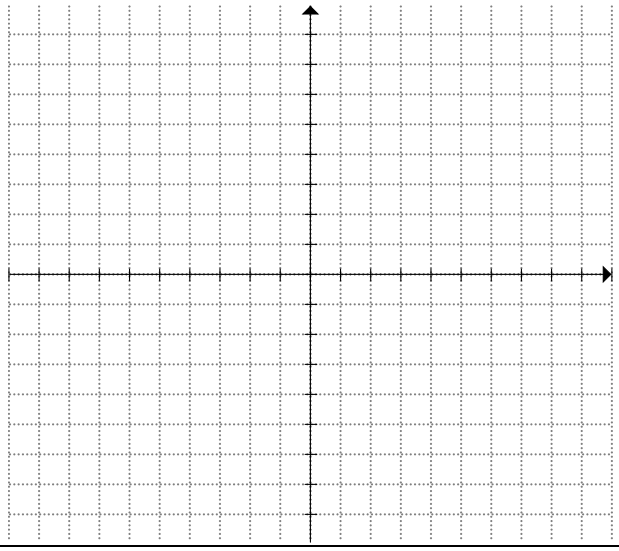

$y = 2x(2x-5)$

c)

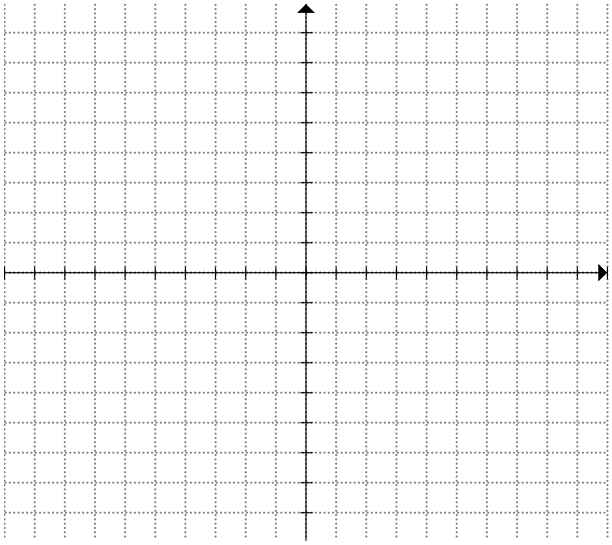

$y = x^2 + 2x - 8$

d)

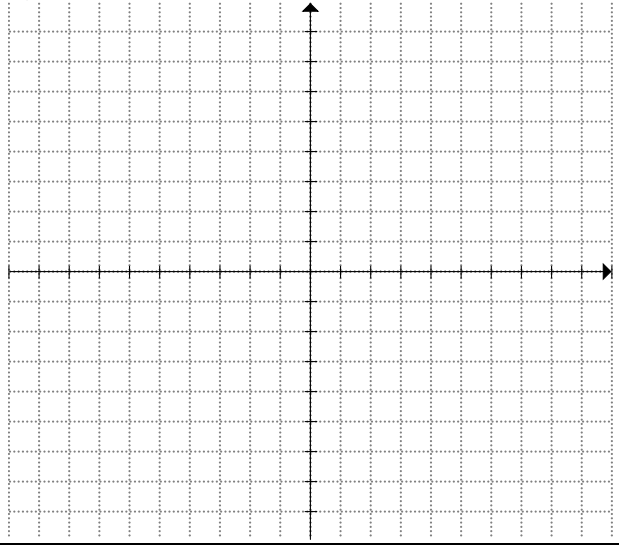

$y = x^2 + 7x + 10$

e)

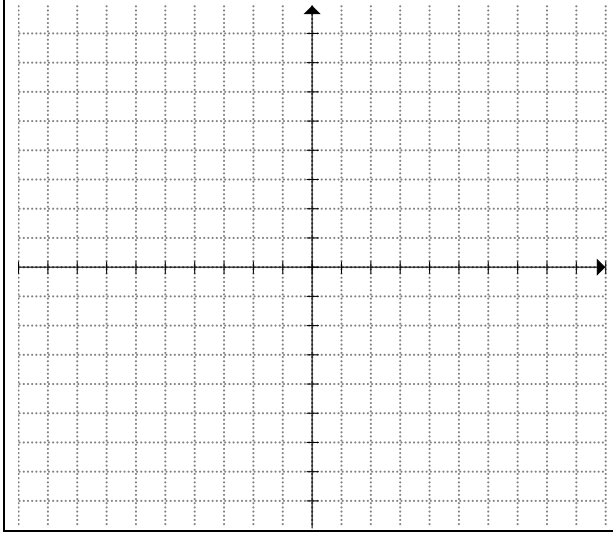

$y = 6x^2 - x - 12$

f)

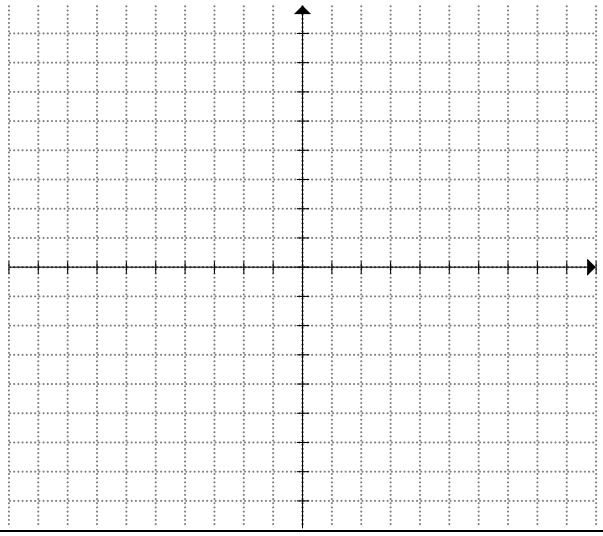

$y = 3x^2 + 18x + 25$

Copyright All Rights Reserved at www.BCMath.ca

3. A pebble is thrown from a bridge into a river at height "h" meters above the river. Let "t" be the number of seconds after the release. If the height of the pebble is given by the equation: $h(t) = -4.9t^2 + 10t + 65$, then:

   a) How high is the pebble after 3 seconds?

   b) What is the vertex of the equation? What does the vertex represent?

   c) What is the domain and range of this scenario and what does it represent?

   d) What is the y-intercept and what does it represent?

4. Tom throws a football from the top of his building. The height of the ball is given by the formula: $h(t) = -3t^2 + 60t + 132$, where "h" is the height of the football and "t" is the number of seconds after the throw.

a)

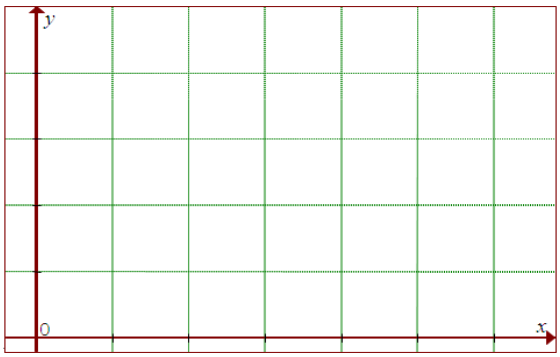

Draw a graph for this scenario and then find the vertex of this equation? Show your work algebraically

b) What is the domain and range of this scenario? Explain it in the context of this question:

c) When will the ball be falling to 150m?

5. A pebble is dropped from a bridge into a river at height "h" meters above. Let "t" be the number of seconds after the release. If $h(t) = 65 - 4.9t^2$, then how high is the pebble after 3 seconds? What is the domain and range of this scenario? When will the pebble hit the ground?

Copyright All Rights Reserved at www.BCMath.ca 

6. Suppose you have 100 m of fencing that will be used to build a rectangular fence around your house
   a) Write a quadratic function in standard form to represent the area of the rectangular lot

   b) What are the coordinates of the vertex? What does the coordinate represent?
   c)

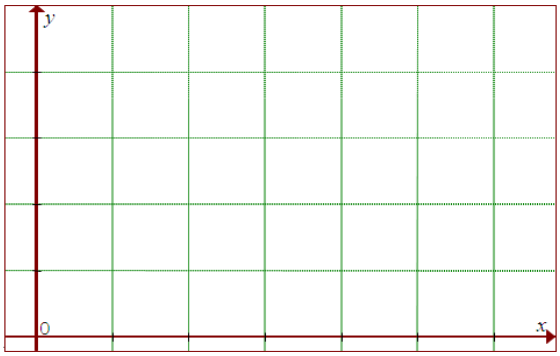

Sketch the graph of the function

7. Determine the domain and range: Determine the vertex of the parabola $y = 3(x-20)(x+22)$

8. A tennis ball is dropped from a balcony. The height of the ball (h) above the ground is given by the formula $h(t) = 78.4 - 4.9t^2$. Where "t" is the number of seconds after release. How high is the balcony from the ground? When will the ball hit the ground?

9. Tom throws a football from the top of his building. The height of the ball is given by the formula: $h(t) = -12t^2 + 7t + 85$, where "h" is the height of the football and "t" is the number of seconds after the throw. What is the domain and range of this scenario? When will the ball be falling to 36m?

Copyright All Rights Reserved at www.BCMath.ca 